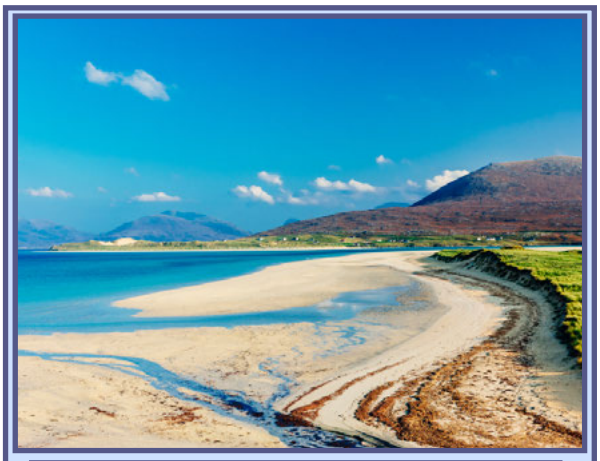

Luskentyre Beach, Isle of Harris

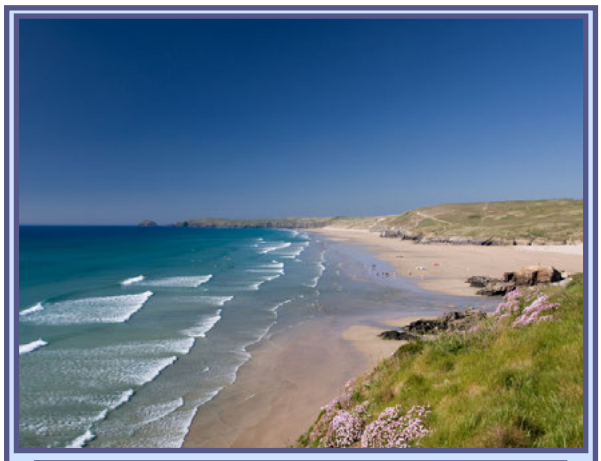

Perranporth Beach, Cornwall

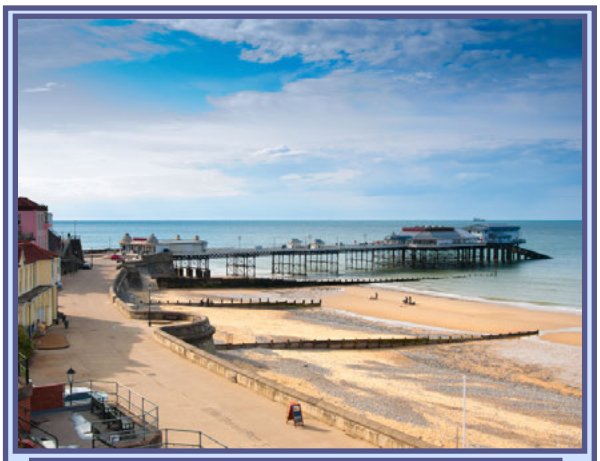

Cromer, Norfolk

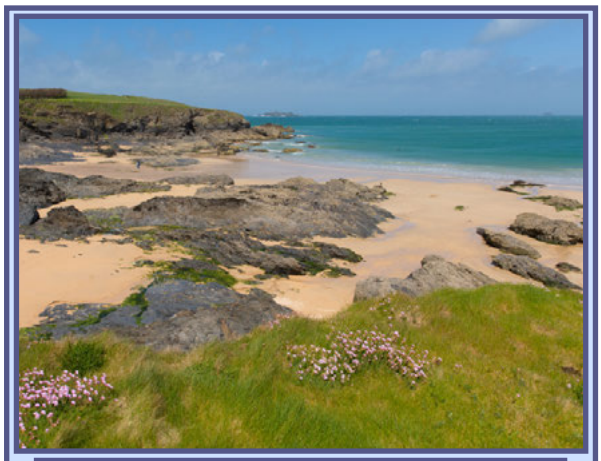

Harlyn Bay, Cornwall

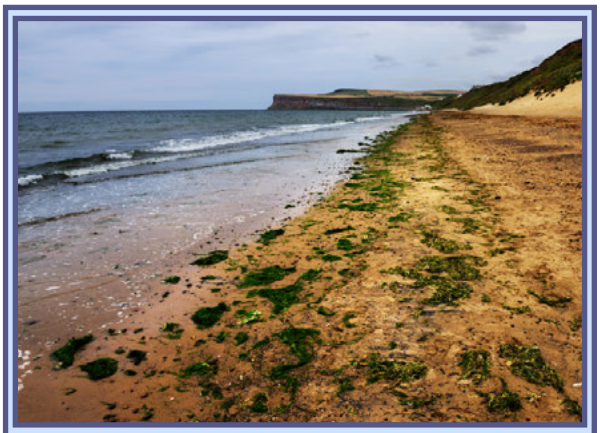

Saltburn by the Sea,

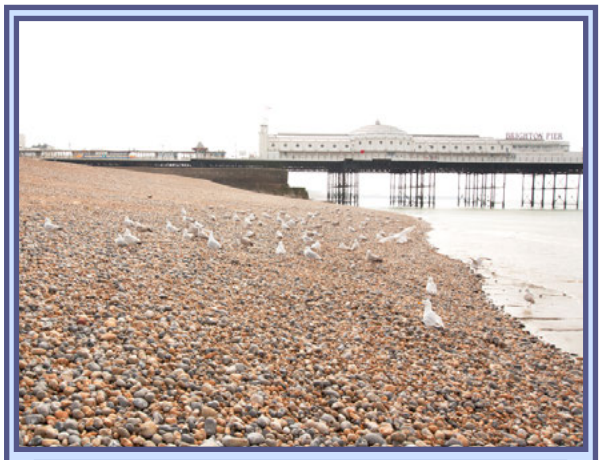

East Riding of Yorkshire

Brighton, East Sussex

Copyright © PlanBee Resources Ltd 2019

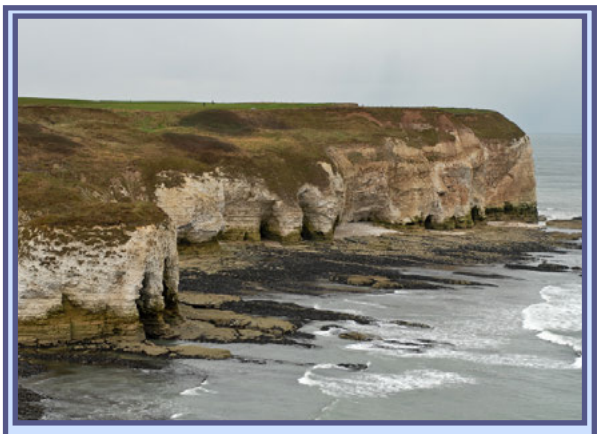

Flamborough, East Riding of Yorkshire

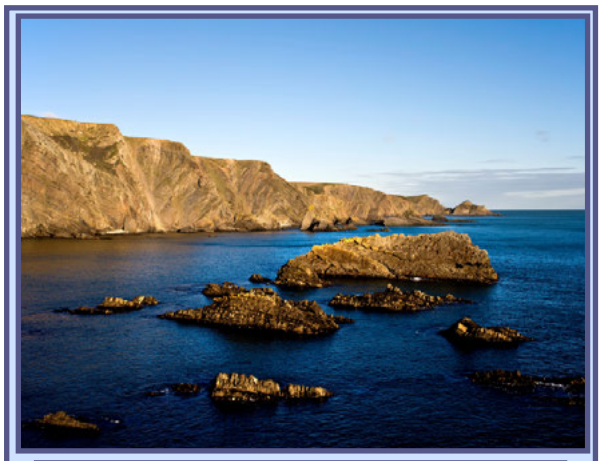

Hartland Point, Devon

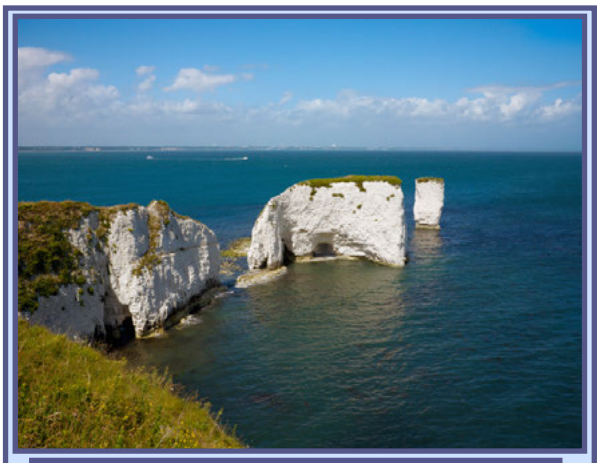

Old Harry Rocks, Dorset

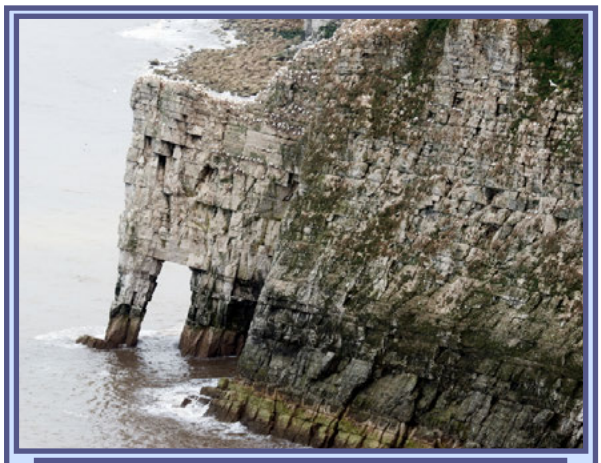

Bempton Cliffs, Yorkshire

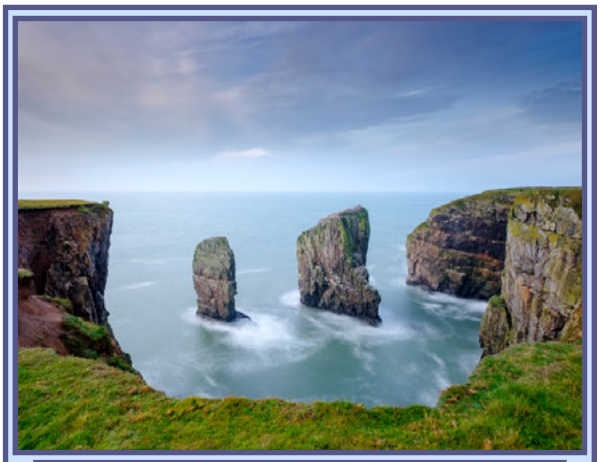

Elegug Stack Bay, Pembrokeshire

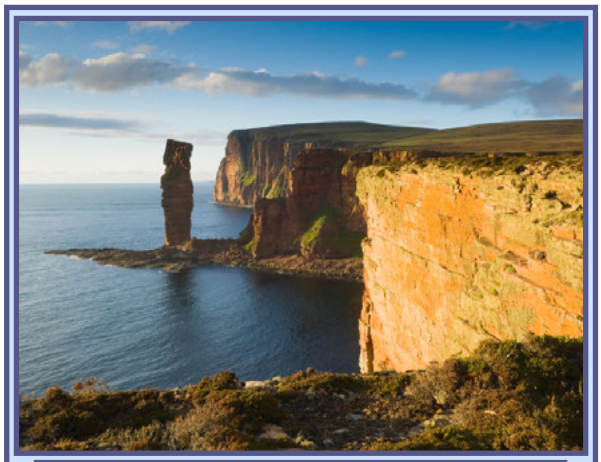

Old Man of Hoy, Orkney Islands

Copyright © PlanBee Resources Ltd 2019

Investigating Coasts

UK Map Sheet

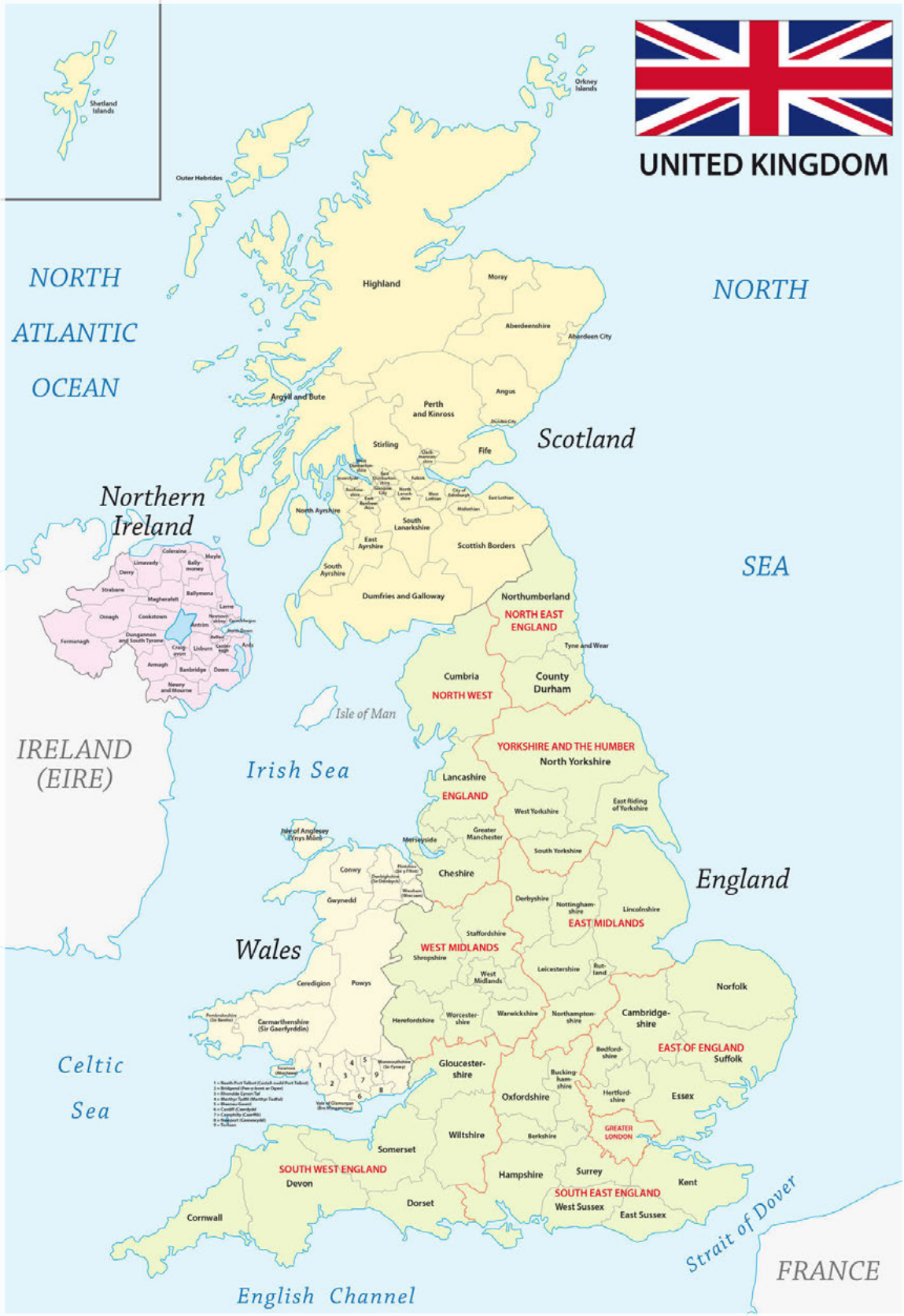

Name: _____ Date: _____

Copyright © PlanBee Resources Ltd 2019

Investigating Coasts

Worksheet 1A

Name: _____ **Date:** _____

Describe how you think these different coastal areas were formed.

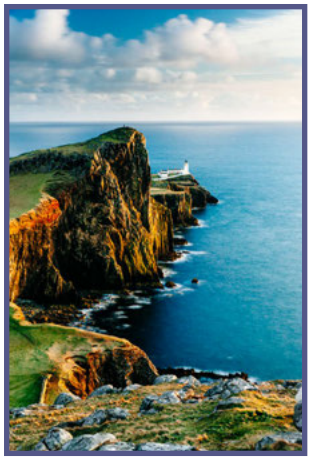

Neist Point, Skye

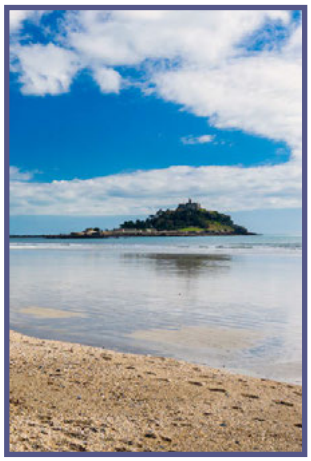

St. Michael's Mount, Cornwall

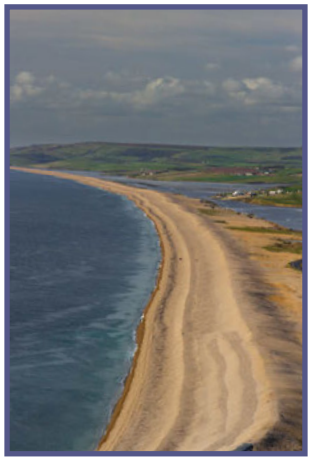

Chesil Beach, Dorset

erosion landform deposits | deposition landform sediment | waves | wind | cliffs | beach

Copyright © PlanBee Resources Ltd 2019

Investigating Coasts

Worksheet 1B

Name: _____ Date: _____

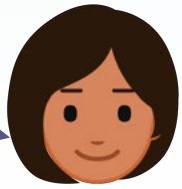

Use an interactive map to help you answer these questions.
You will need to be able to zoom in and out.

What is the coast like in Kynance Cove, Cornwall, England?

Name three coastal towns in Tunisia:

Why do you think Laguna Beach in California, USA, is popular with sun-bathers and holiday-makers?

What is the most southern coastal town in Australia? What is the coast like there?

What is the coast like near Wick, Scotland?

What is the coast of Rarotonga (one of the Cook Islands) like?

Copyright © PlanBee Resources Ltd 2019