Hours Before and Hours After

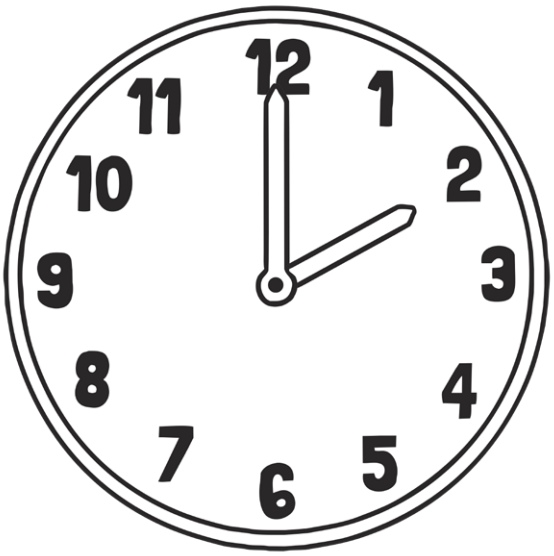

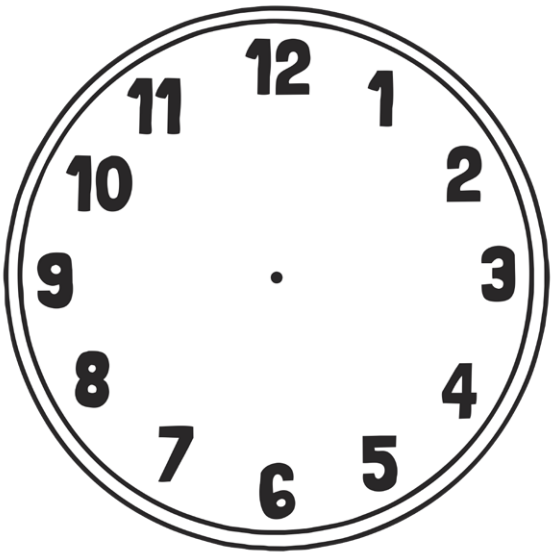

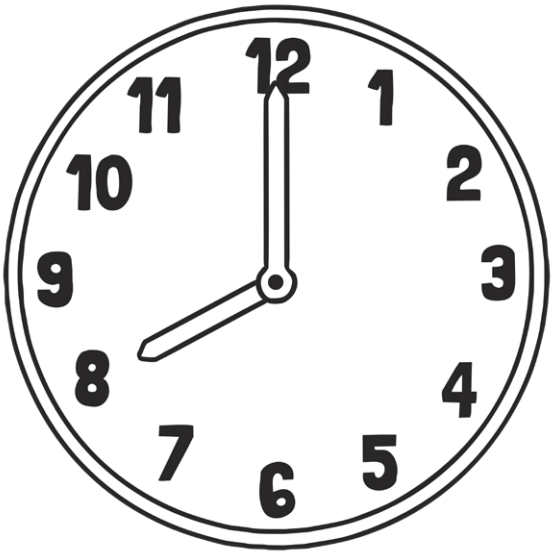

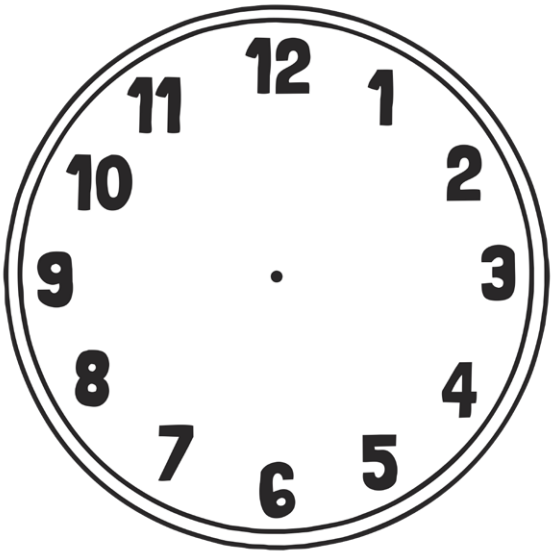

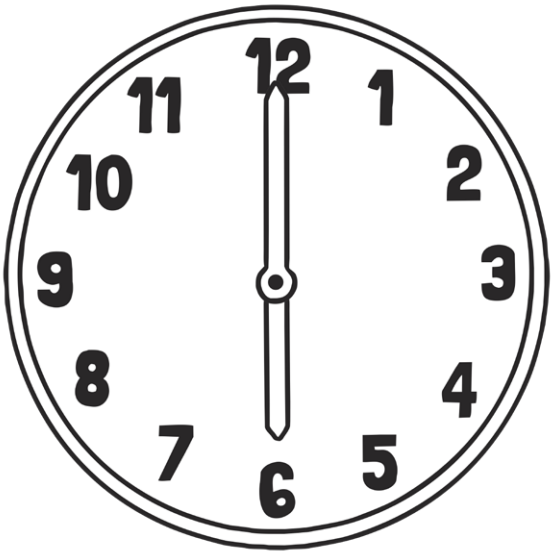

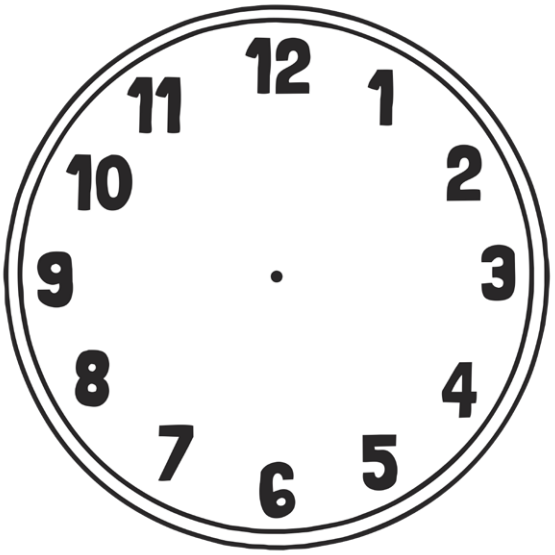

Draw hands on the clock to show the time **one hour before**.

visit twinkl.com

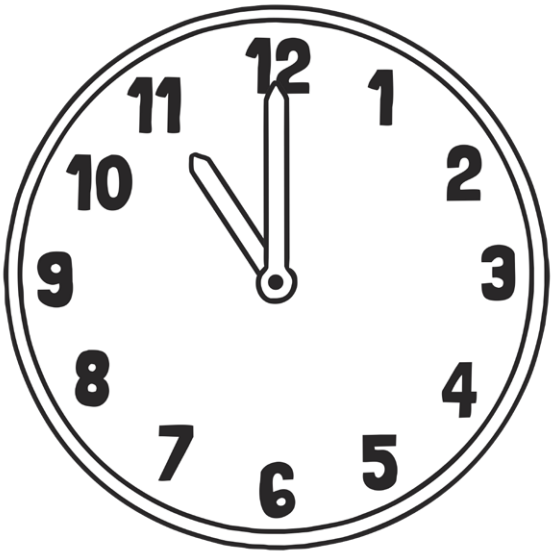

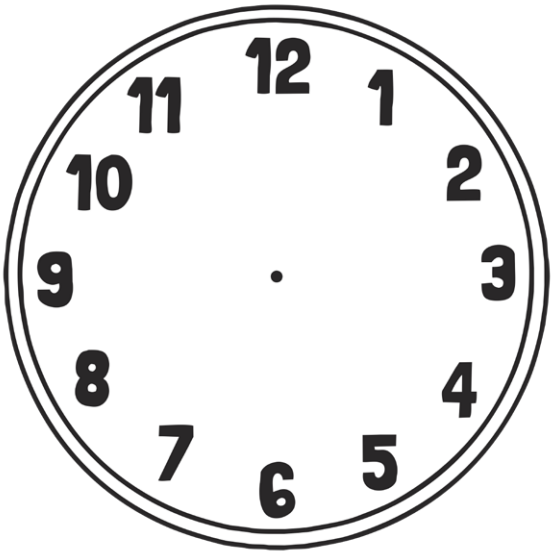

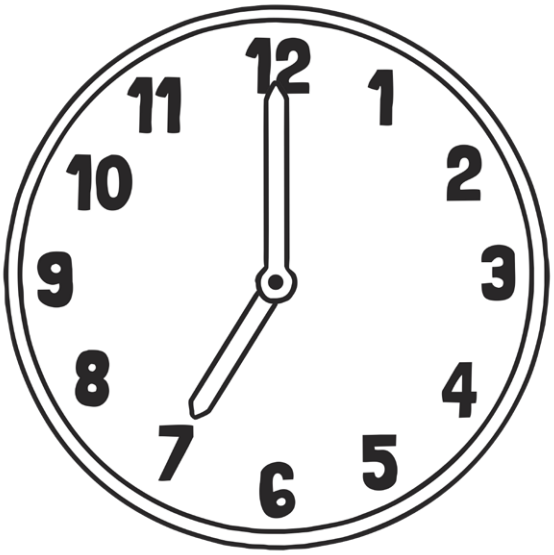

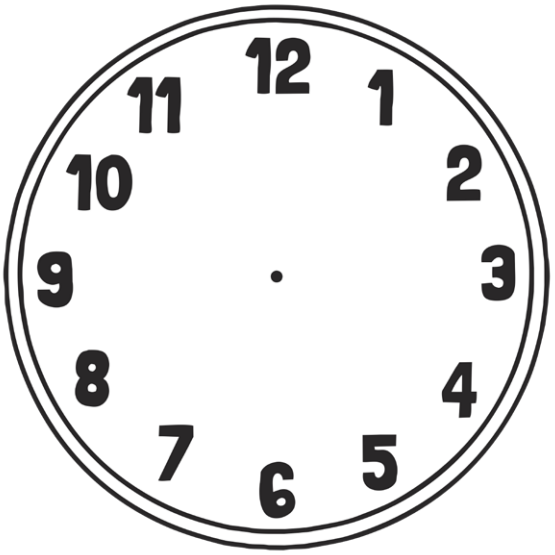

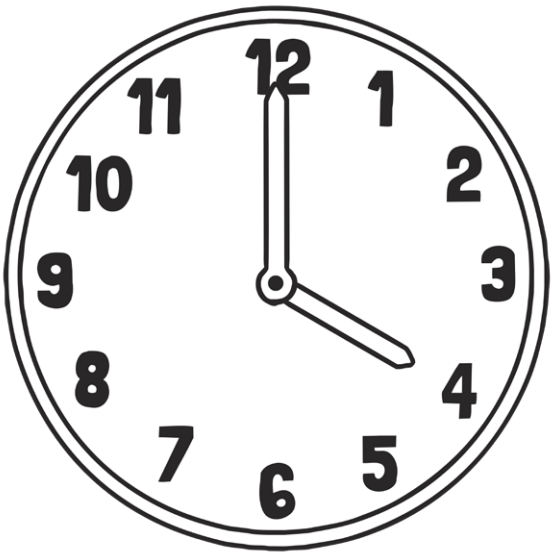

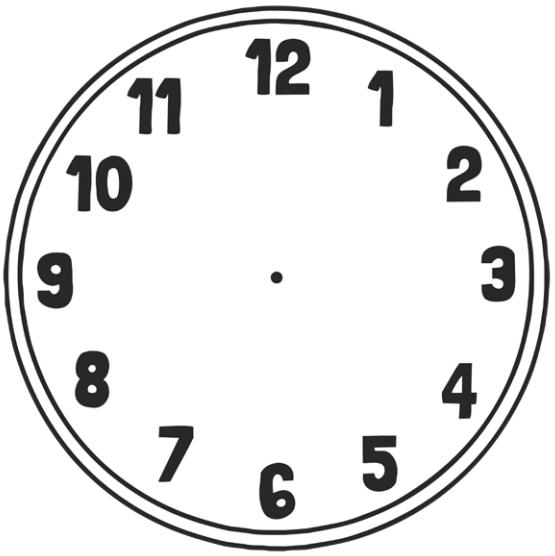

Draw hands on the clock to show the time **one hour after**.

visit twinkl.com

Hours Before and Hours After **Answers**

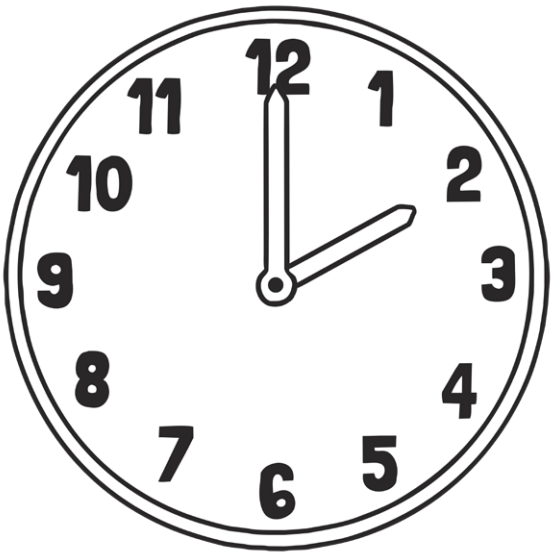

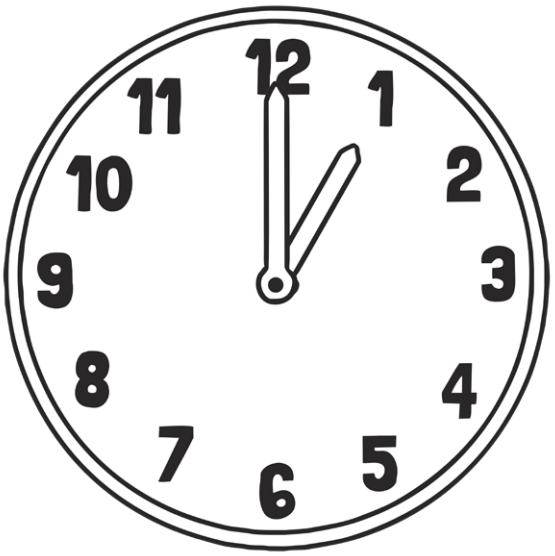

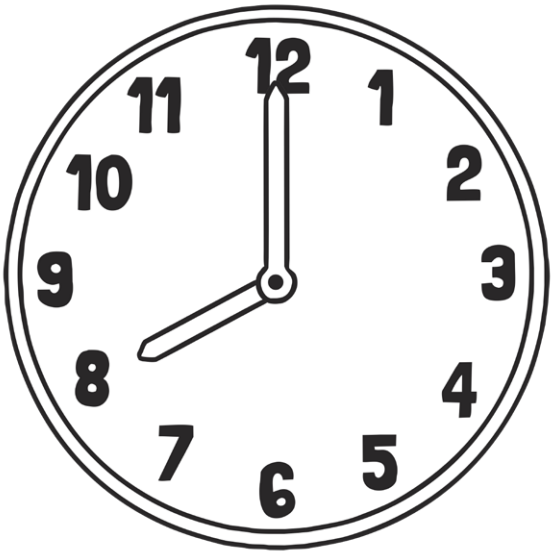

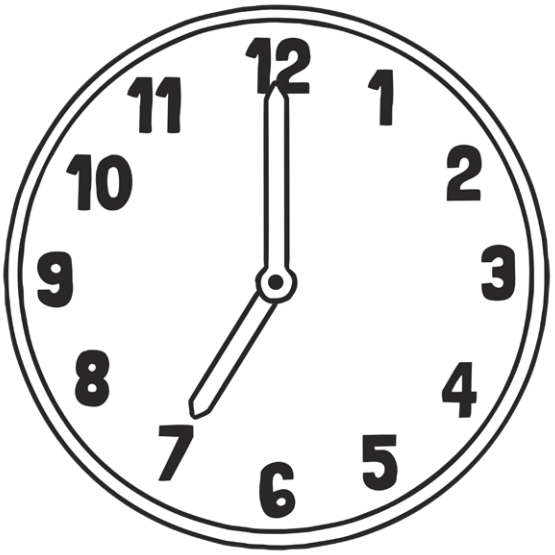

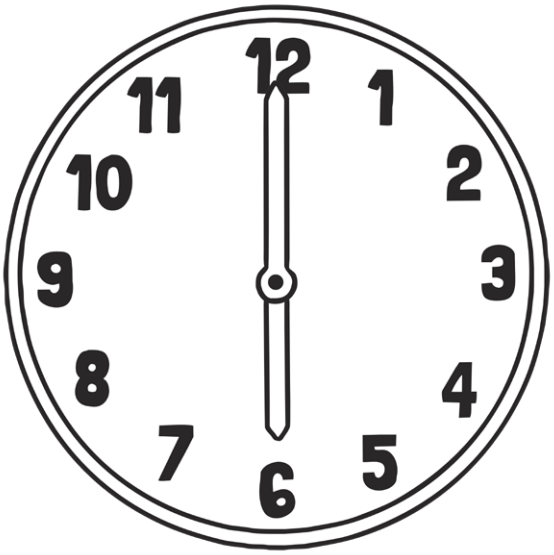

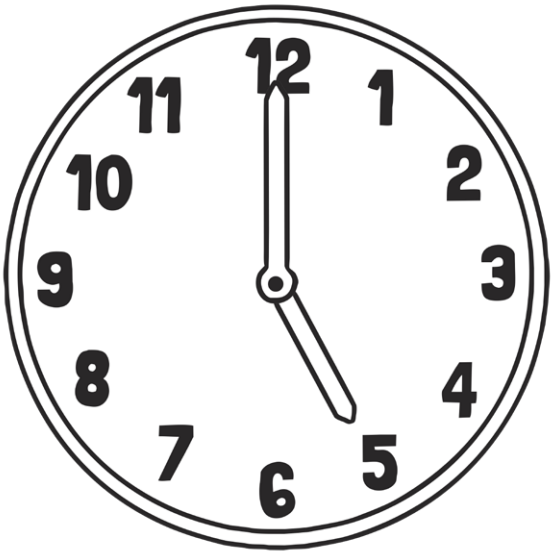

Draw hands on the clock to show the time **one hour before**.

visit twinkl.com

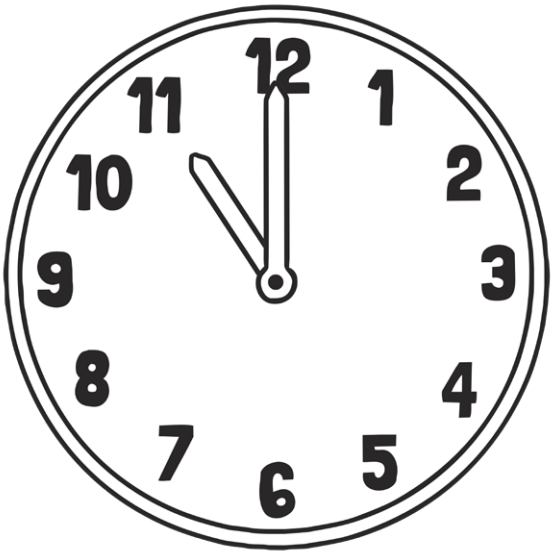

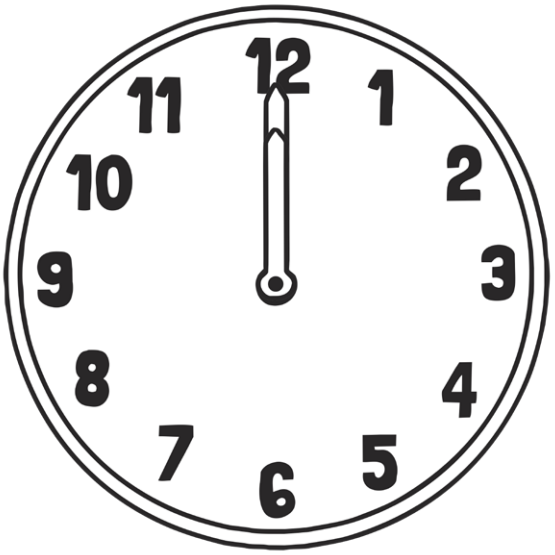

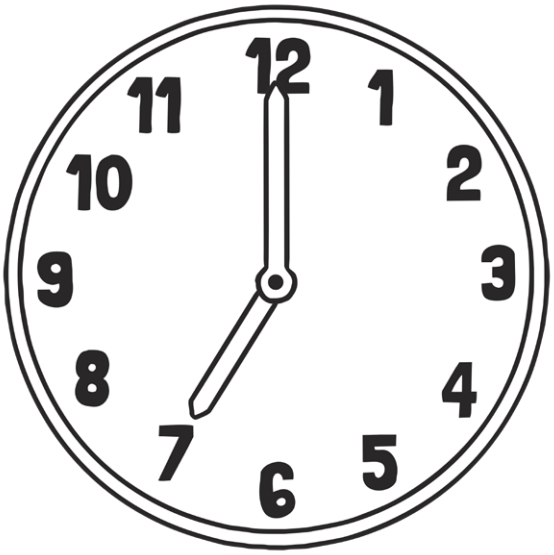

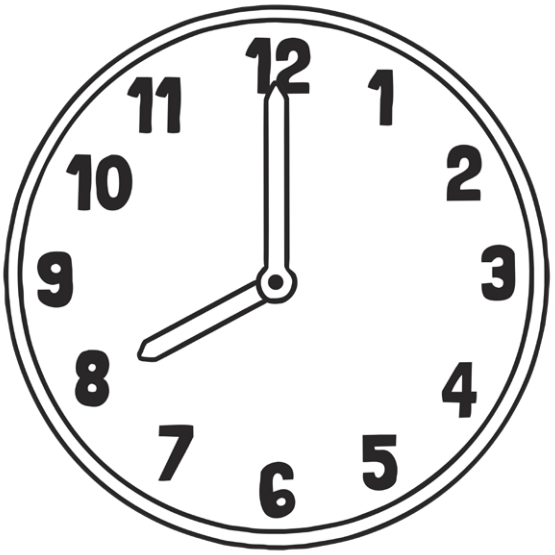

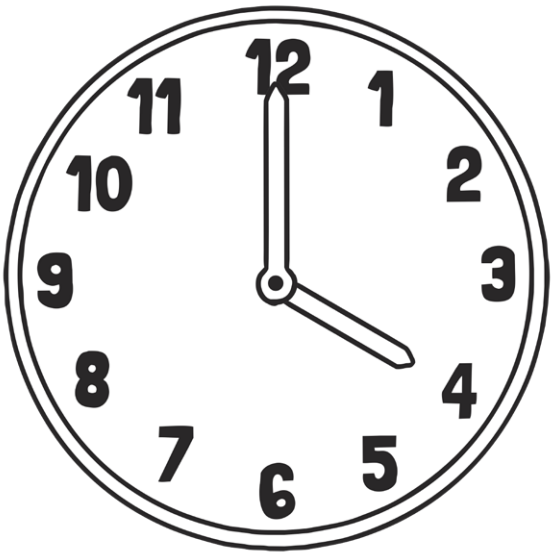

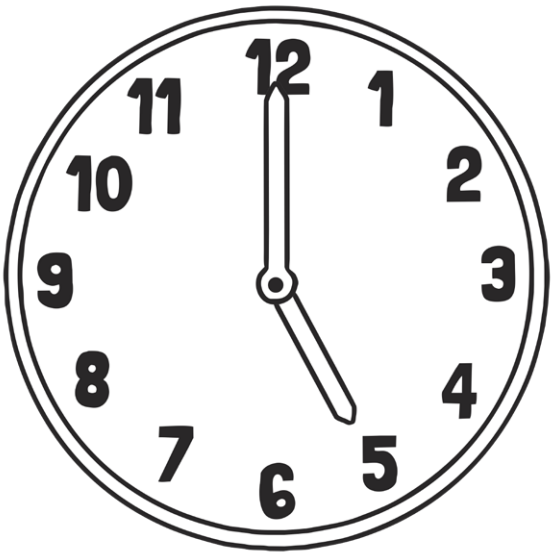

Draw hands on the clock to show the time **one hour after**.

visit twinkl.com

Hours Before and Hours After

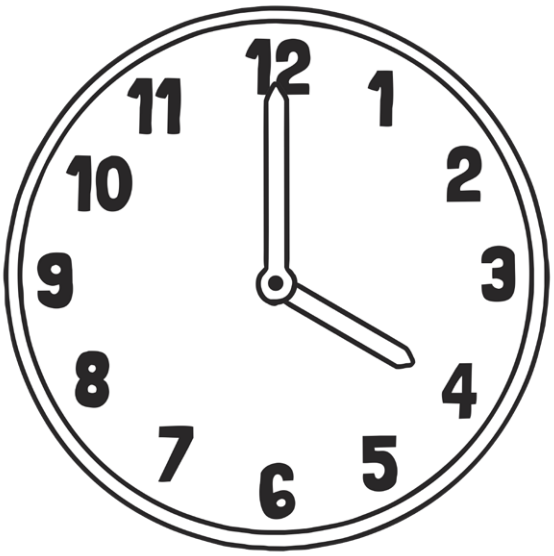

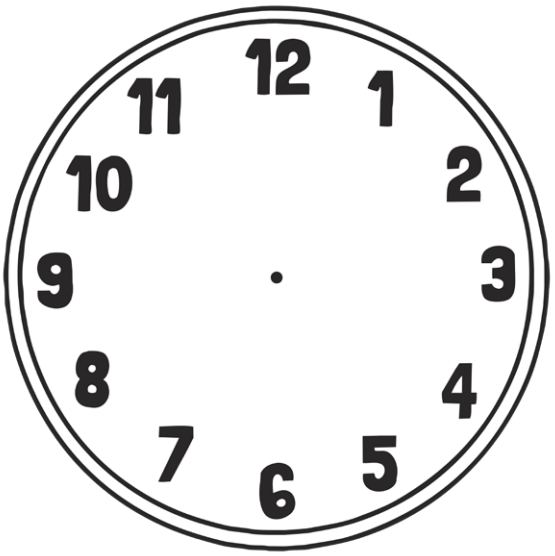

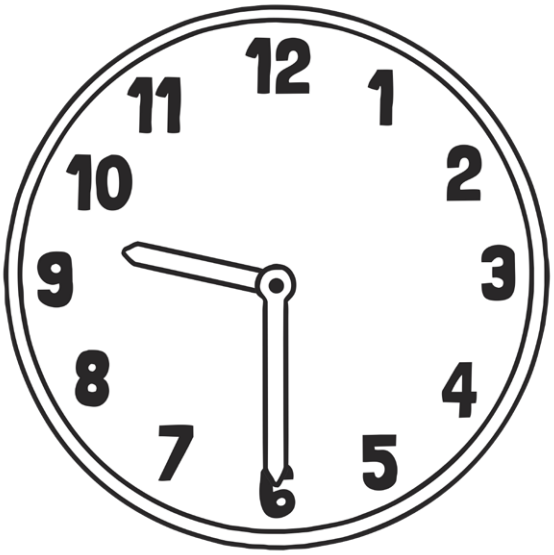

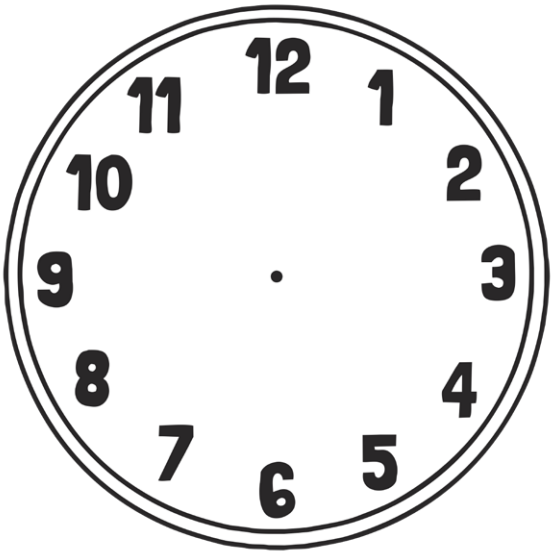

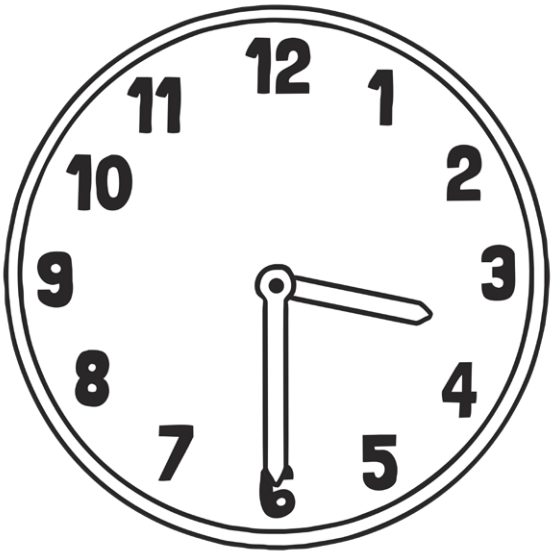

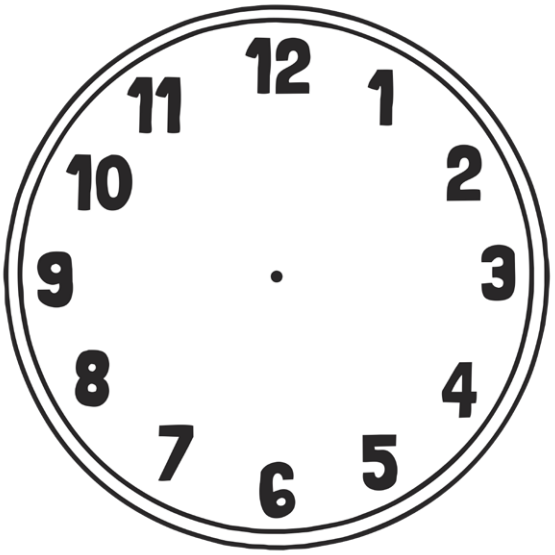

Draw hands on the clock to show the time **one hour before**.

visit twinkl.com

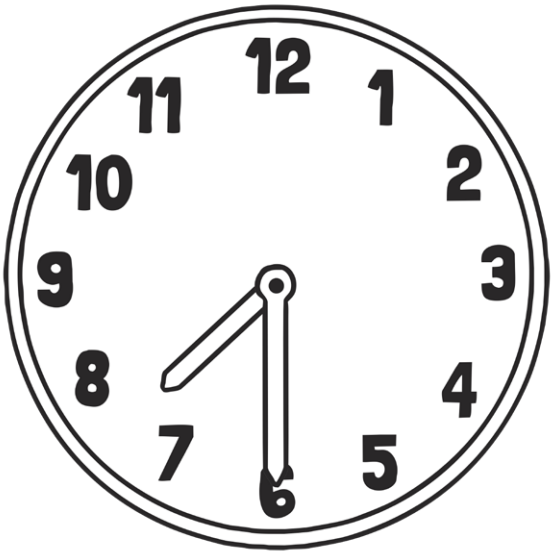

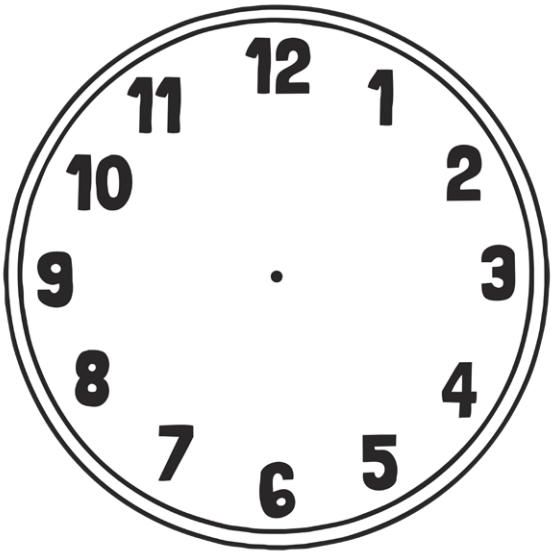

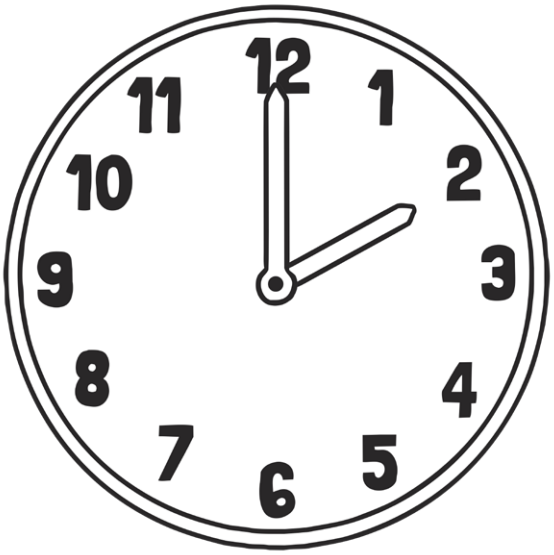

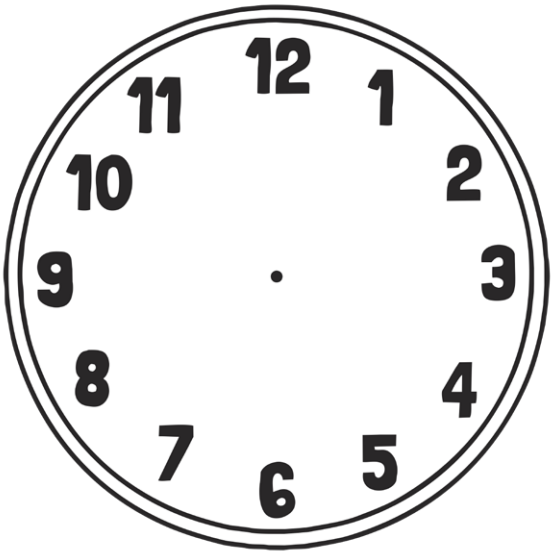

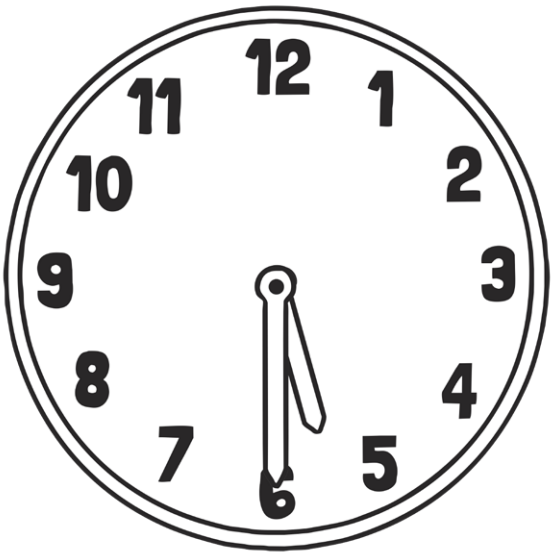

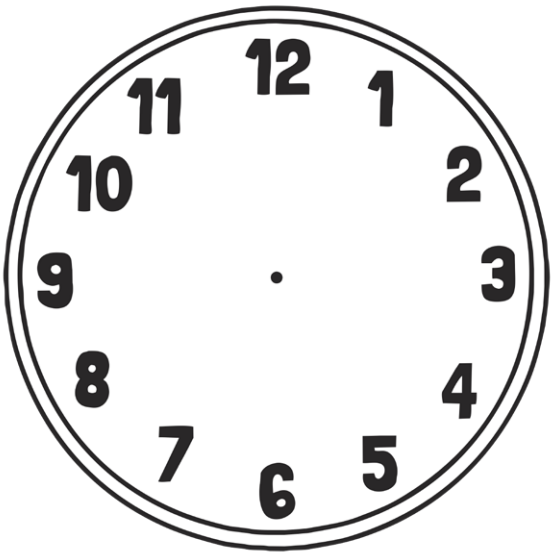

Draw hands on the clock to show the time **one hour after**.

visit twinkl.com

Hours Before and Hours After **Answers**

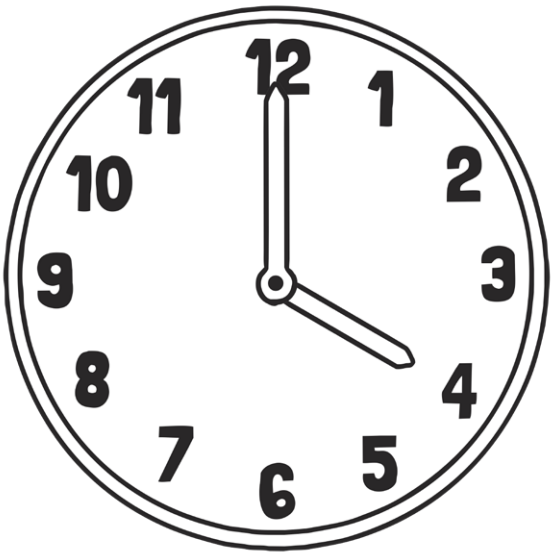

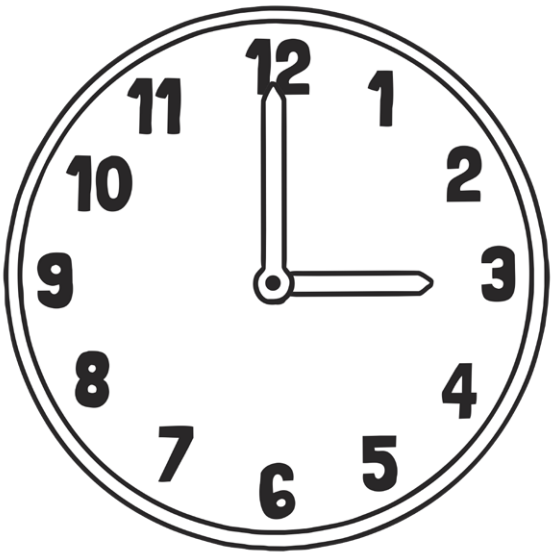

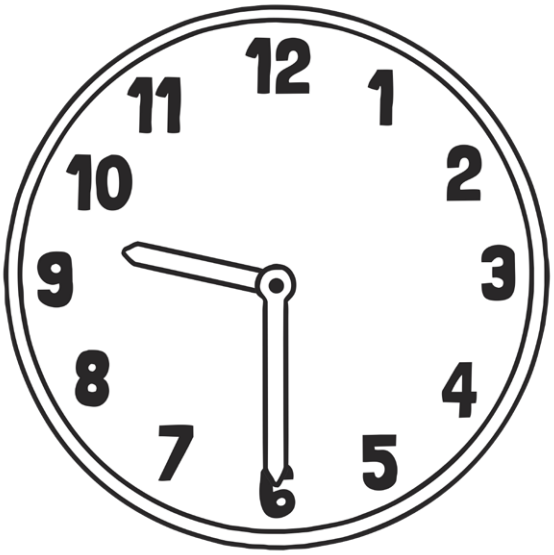

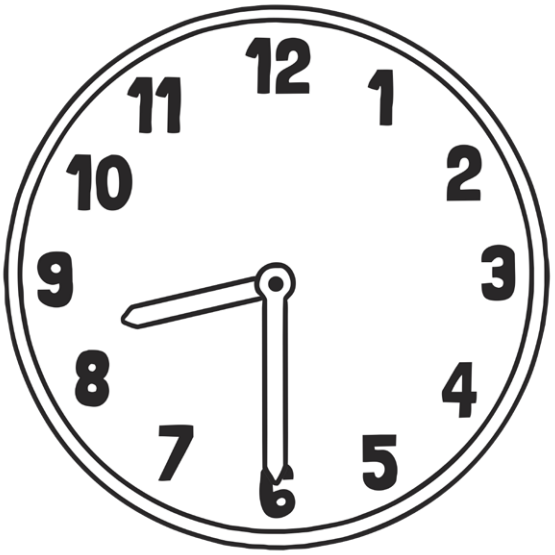

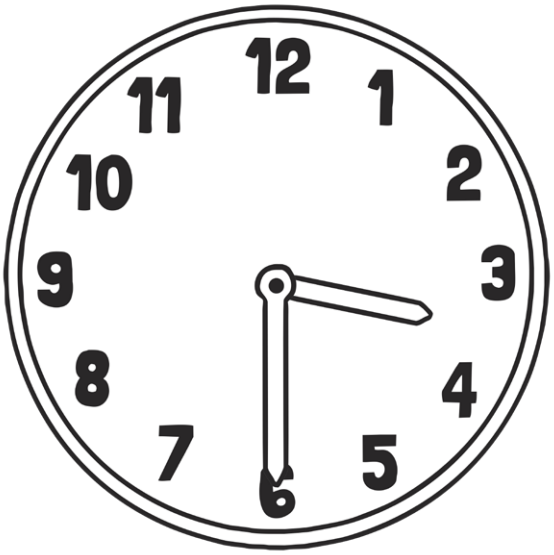

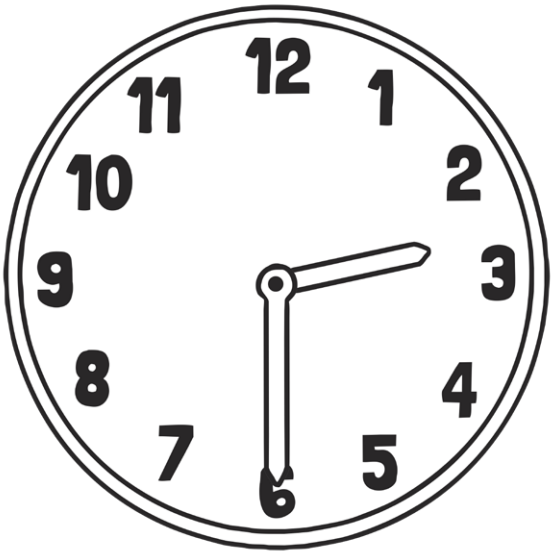

Draw hands on the clock to show the time **one hour before**.

visit twinkl.com

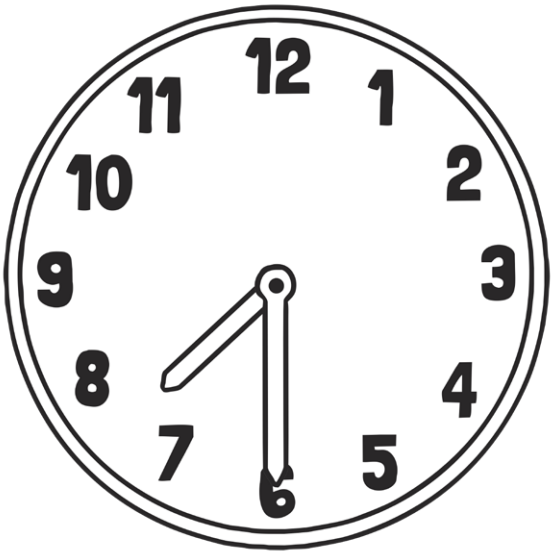

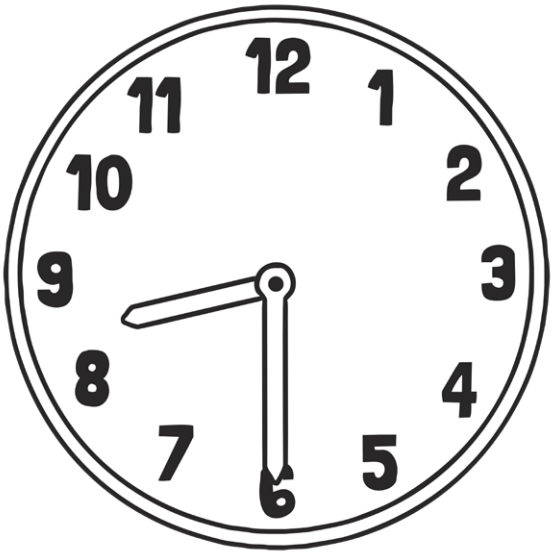

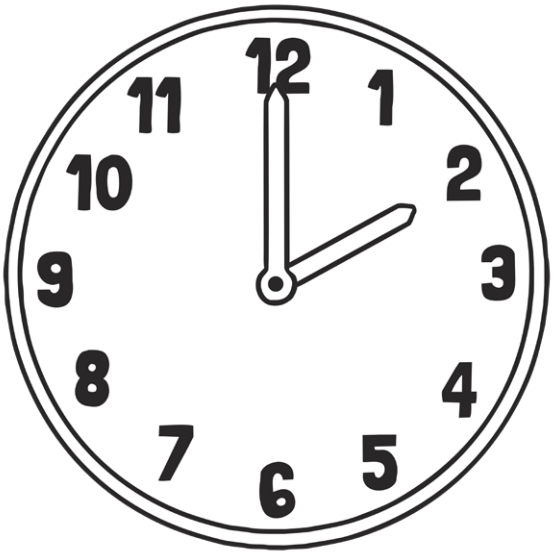

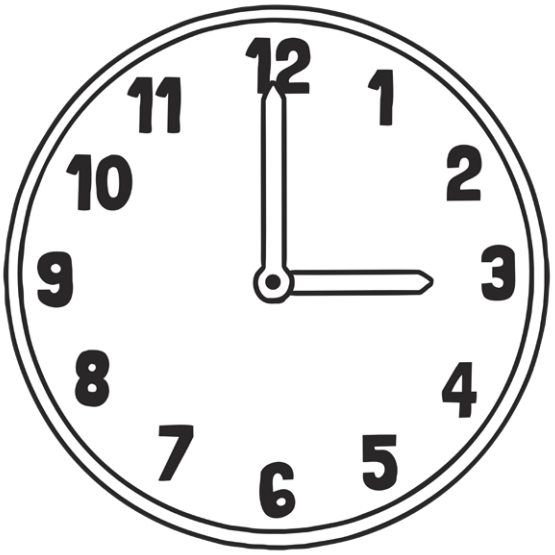

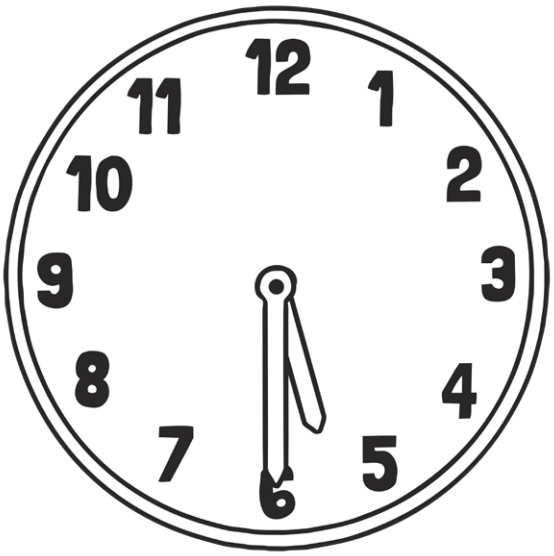

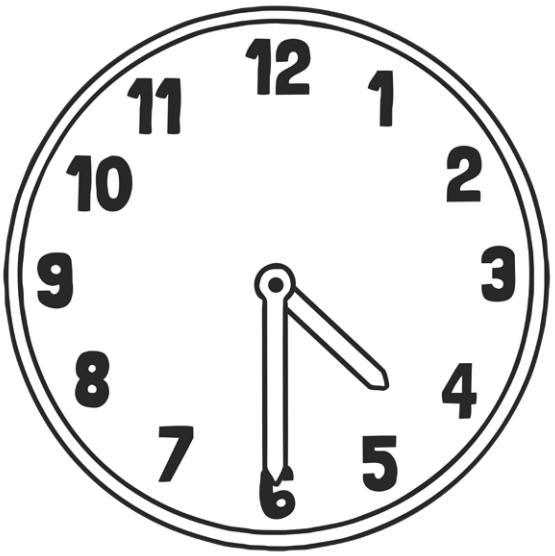

Draw hands on the clock to show the time **one hour after**.

visit twinkl.com

Hours Before and Hours After

Draw the clock hands to show the time **one hour before.**

Draw the clock hands to show the time **one hour after.**

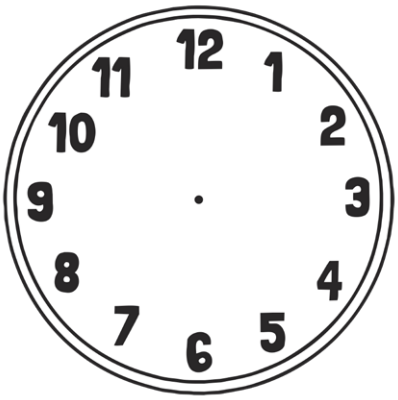

half past ten

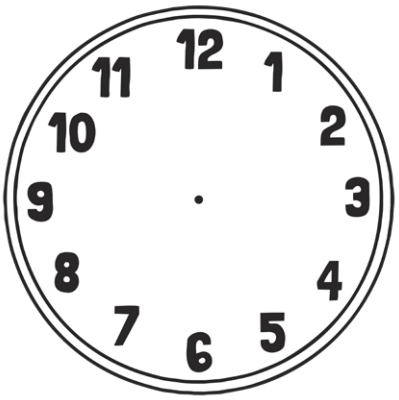

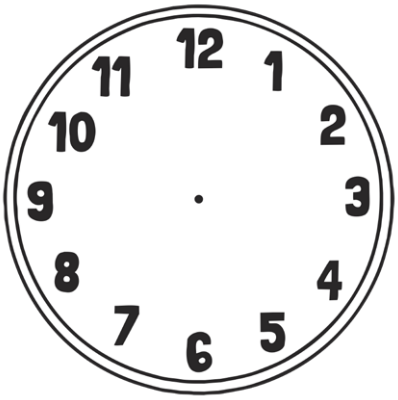

twelve o'clock

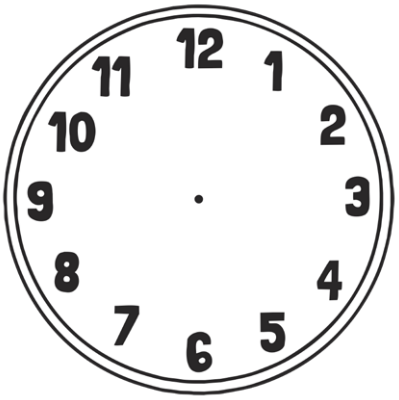

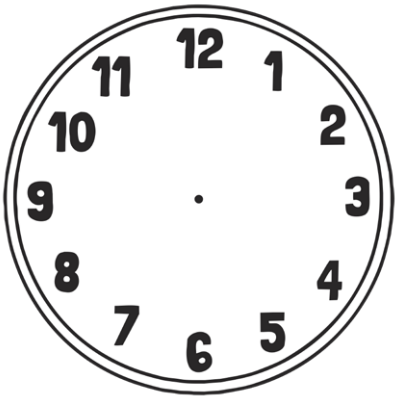

six o'clock

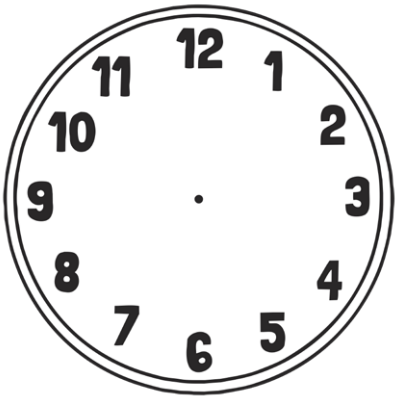

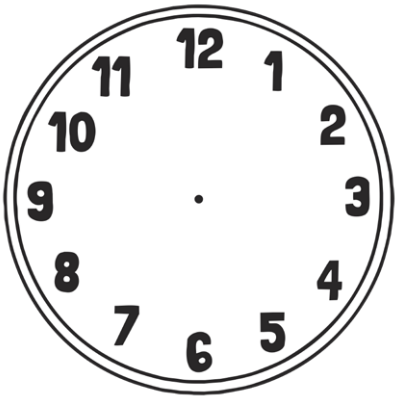

half past two

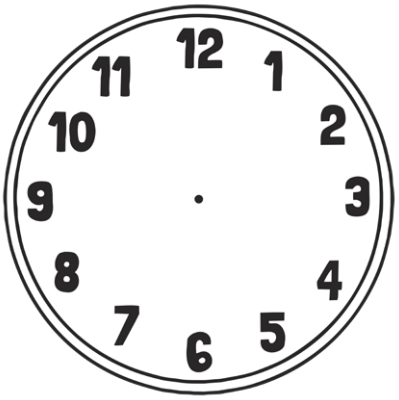

Hours Before and Hours After **Answers**

Draw the clock hands to show the time **one hour before.**

Draw the clock hands to show the time **one hour after.**

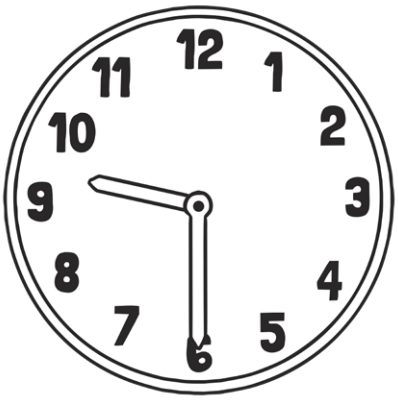

half past ten

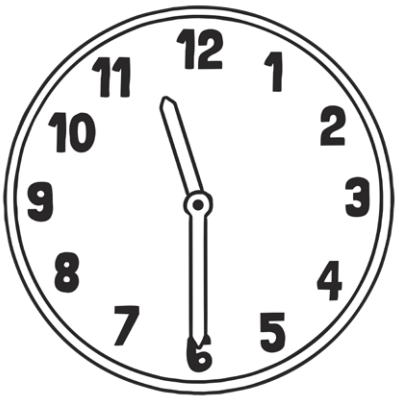

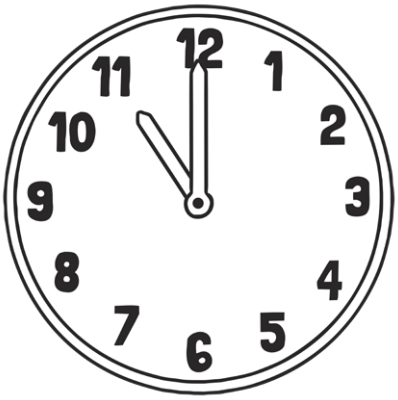

twelve o'clock

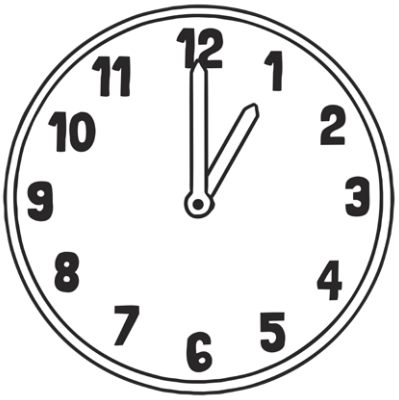

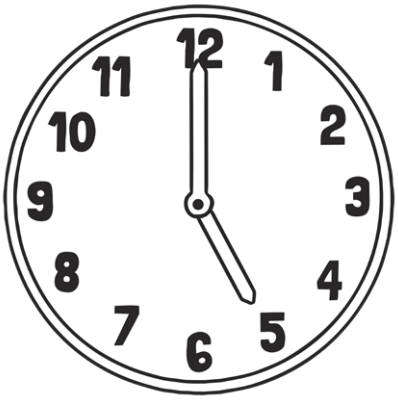

six o'clock

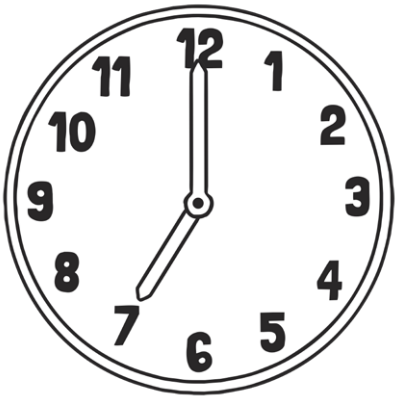

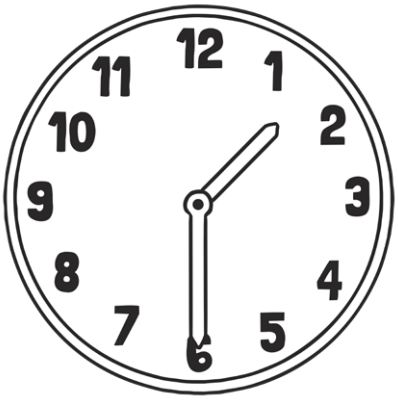

half past two

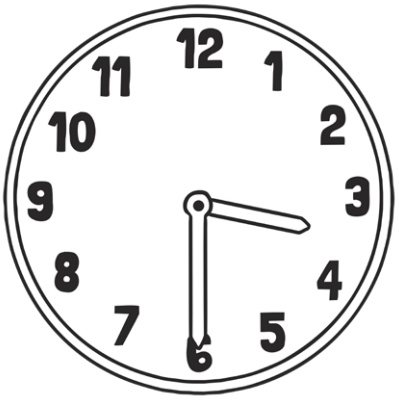